Name _____ Period _____

4.01 sec.

youtube how to draw an angle

Measuring Angles

Ex. 1

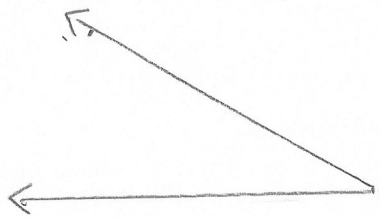

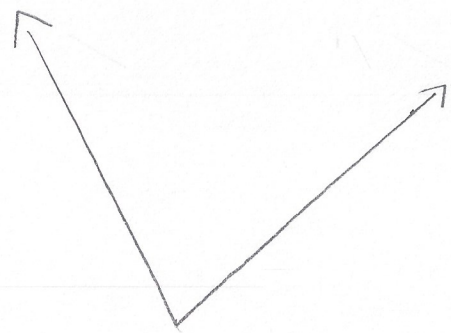

Ex. 2

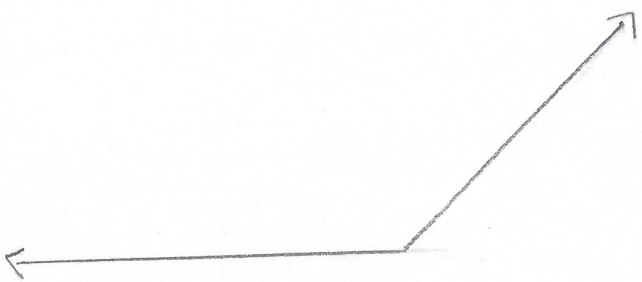

Ex. 3